




Uzupełnij działania w oparciu o podany przykład.




$$3 - 1 = 2$$




$$5 - 2 = \square$$



$$5 - \square = \square$$



$$\square - \square = \square$$



$$\square - \square = \square$$